Y1 Maths Homework

11.3.22

1

What number is represented in the grid?

Tens	Ones
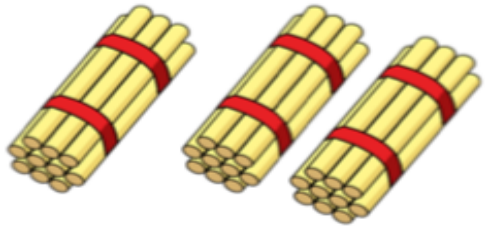	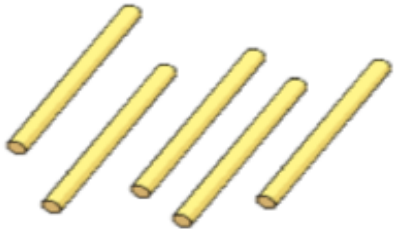

There are ___ tens and ___ ones.

___ tens + ___ ones = ___

2

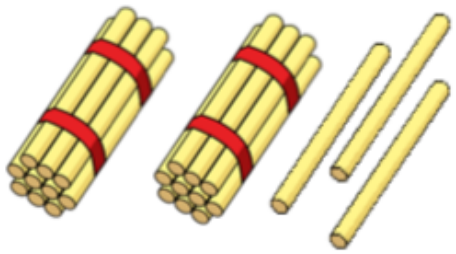

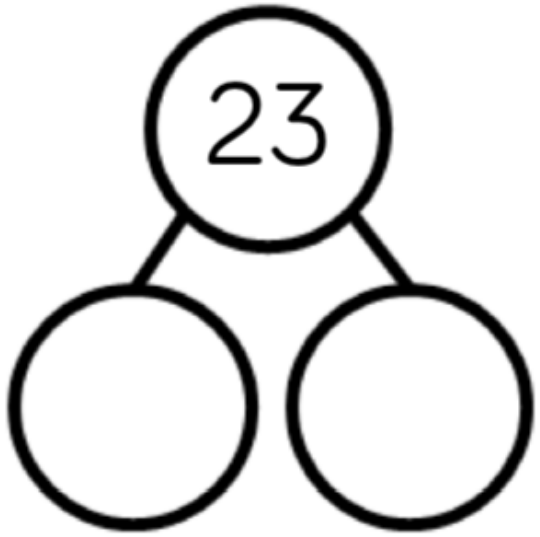

There are ___ tens and ___ ones.

___ tens + ___ ones = 23

3

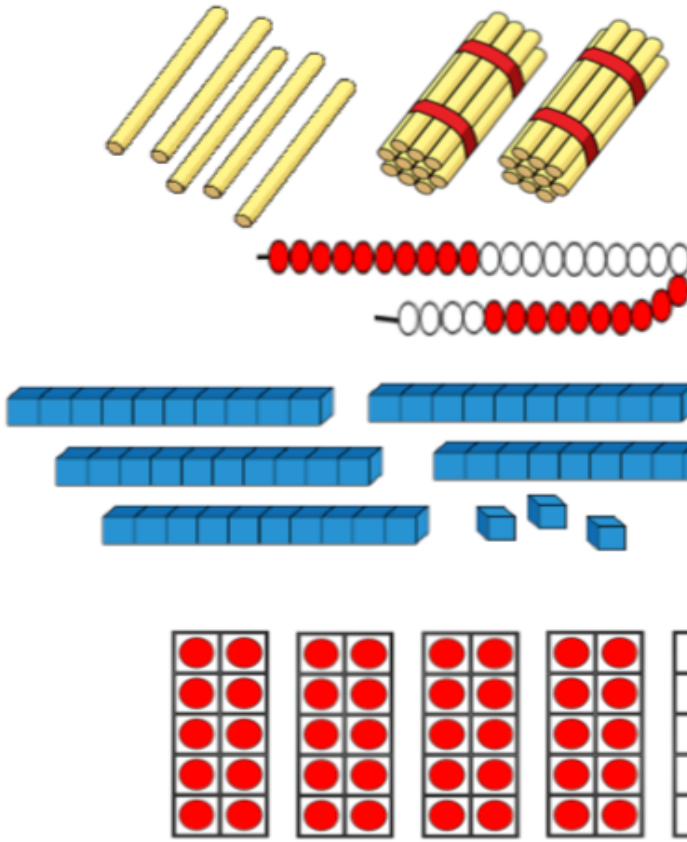

Match the pictures and words.

- Four tens and three ones
- Two tens and five ones
- Three tens and four ones
- Three ones and five tens

How many?

4

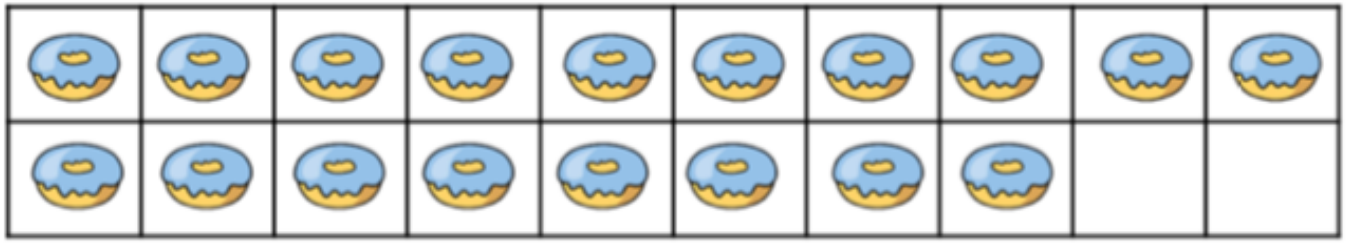

Fill in the blanks:

There are ___ donuts.

One more than ___ is ___

There are ___ donuts. One less than ___ is ___

Challenge

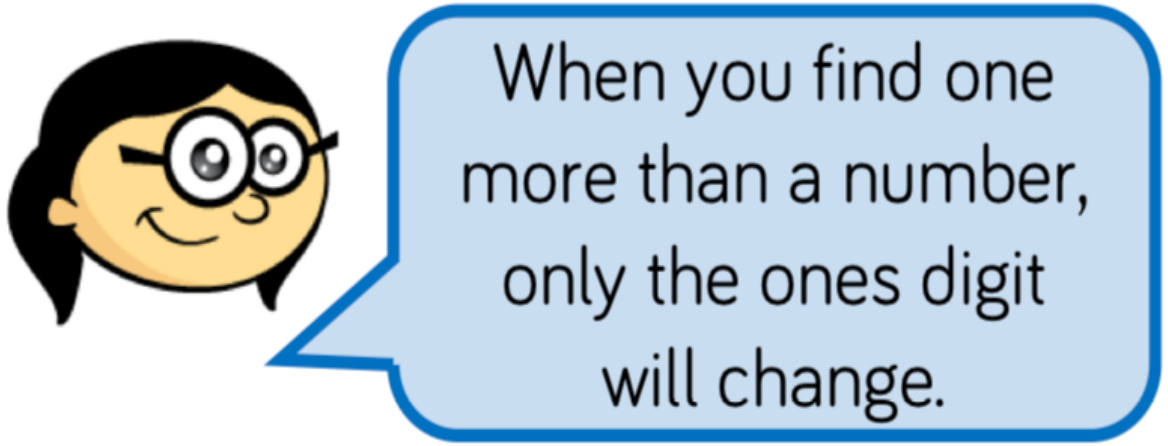

Always, sometimes, never...

Convince me using some examples.