Name: _____ Class: _____ Date: _____

Worksheet 4

Solving Word Problems

1

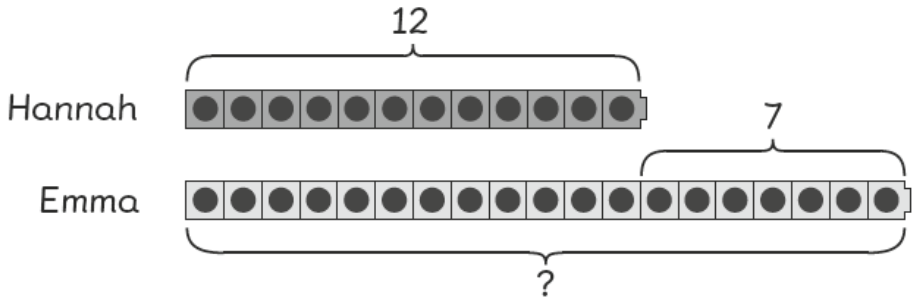

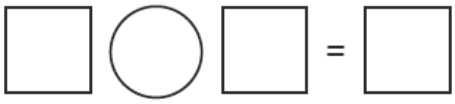

Hannah makes 12 paper flowers.
Emma makes 7 more paper flowers than Hannah makes.
How many paper flowers does Emma make?

Emma makes ☐ paper flowers.

2

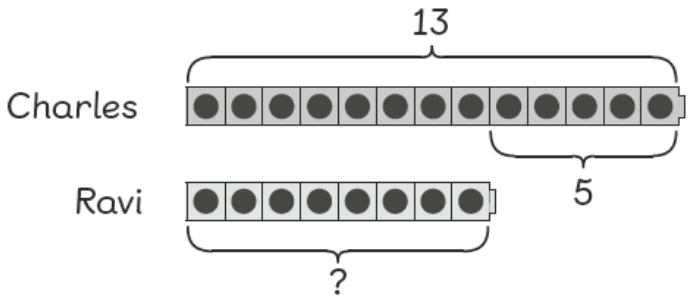

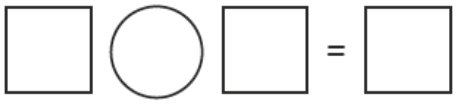

Charles collects 13 leaves.
Ravi collects 5 fewer leaves than Charles collects.
How many leaves does Ravi collect?

Ravi collects ☐ leaves.

Copyright © 2014 Maths — No Problem! and produced in collaboration with Shing Lee Publishers Pte Ltd.

3 Amira has 15 sweets.
Lulu has 11 sweets.
Who has fewer sweets? How many fewer?

□ ○ □ = □

Lulu has □ fewer sweets than Amira.

4 Charles has 11 marbles.
Sam has 18 marbles.
Who has more marbles? How many more?

□ ○ □ = □

Sam has □ more marbles than Charles.

Copyright © 2014 Maths — No Problem! and produced in collaboration with Shing Lee Publishers Pte Ltd.