Volume of Irregular Shapes

What is the volume of each shape below?

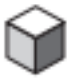 = 1 cubic unit

1.

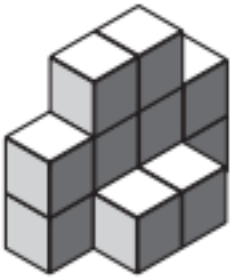

2.

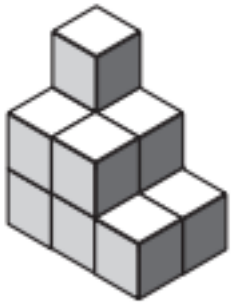

3.

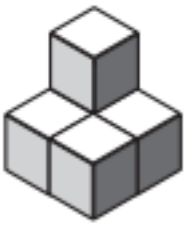

4.

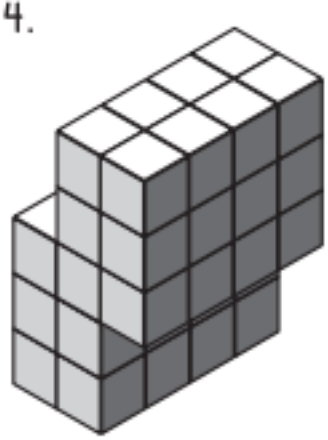

5.

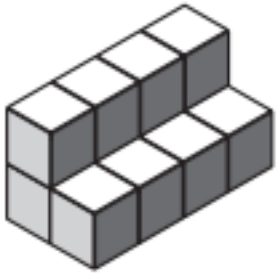

6.

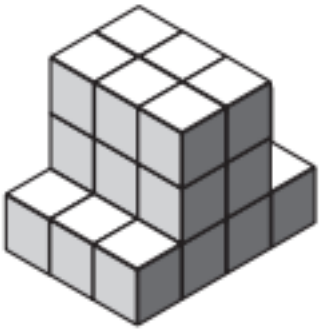

7.

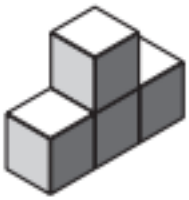

8.

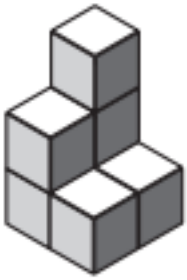

9.

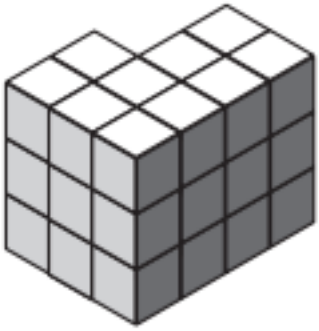

10.

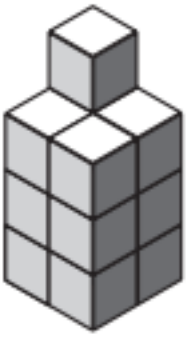