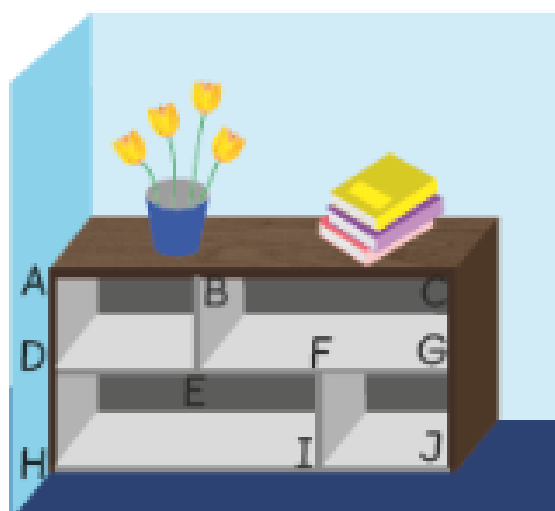


- 1 Find vertical lines in your room.
Find horizontal lines in your room.

vertical lines	horizontal lines

- 2 Look at the shelf.



- (a) List 5 horizontal lines.


, , , ,

- (b) List 3 vertical lines that have the same length.


, ,

Finding Vertical and Horizontal Lines

1 Colour the vertical lines in the picture below.

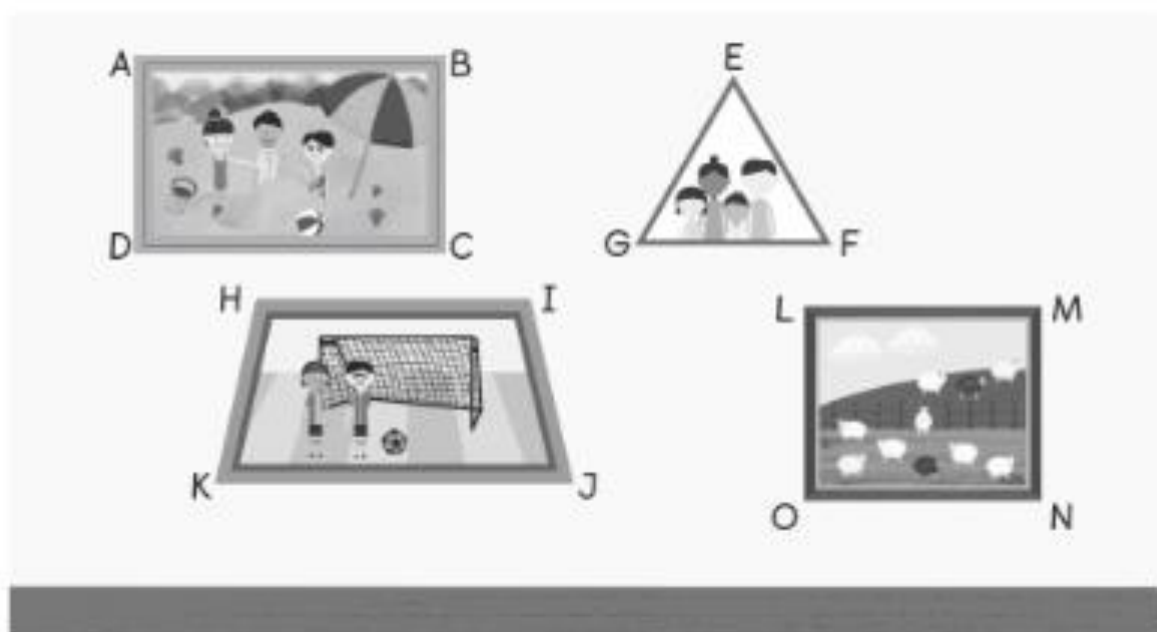


2 Colour the horizontal lines in the picture below.



3

Below are some paintings that hang on the wall of a room.



- (a) List all the horizontal lines.

- (b) List all the vertical lines.

- (c) Which horizontal lines have the same length?

- (d) Which vertical lines have the same length?