Turns

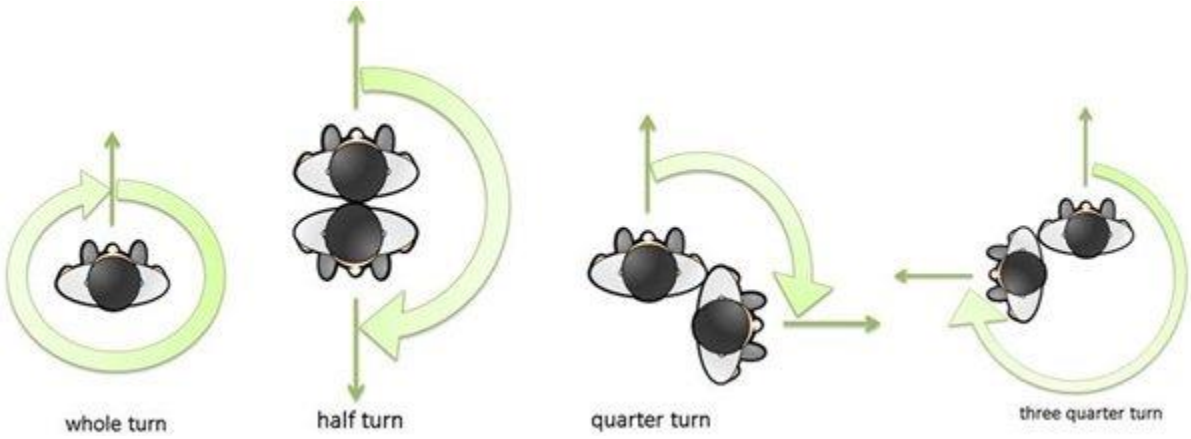

To recognise and make a quarter-turn, half-turn, three-quarter-turn and a whole-turn

To recognise and make a quarter-turn, half-turn, three-quarter-turn and a whole-turn

Clockwise and Anti-Clockwise

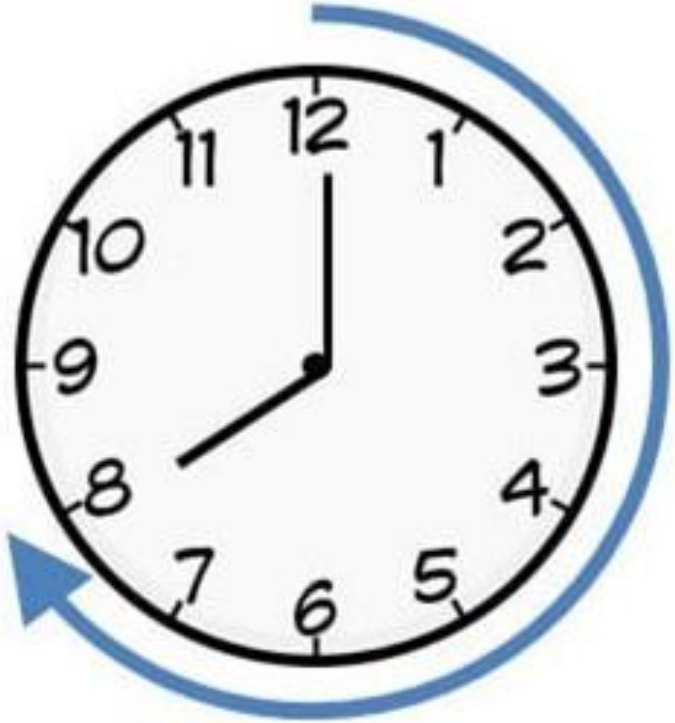

Clockwise

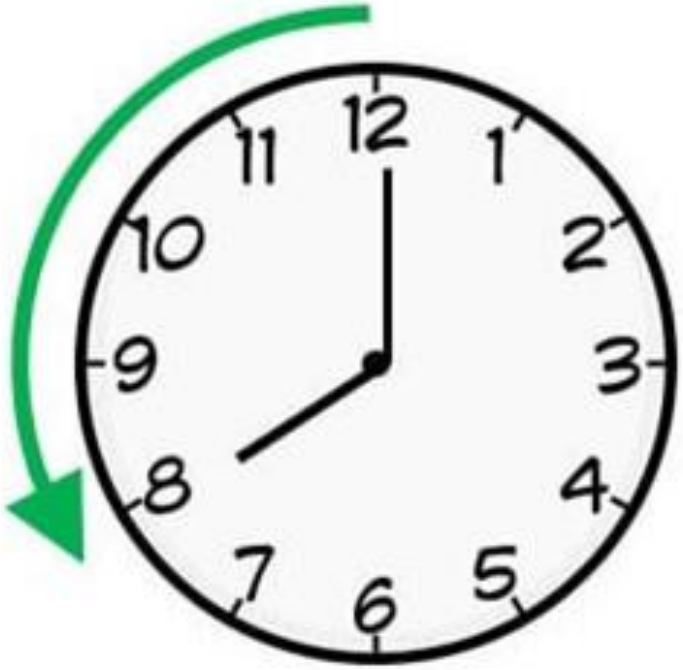

Anti-Clockwise

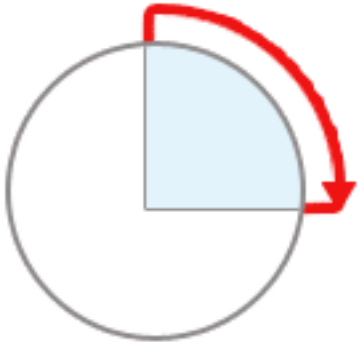

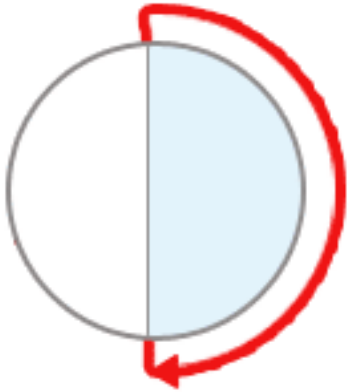

1 right angle
quarter turn
90°

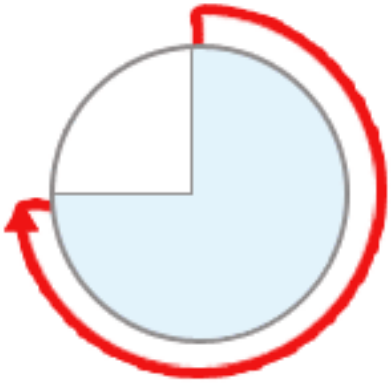

2 right angles
2 quarter turns or half turn
180°

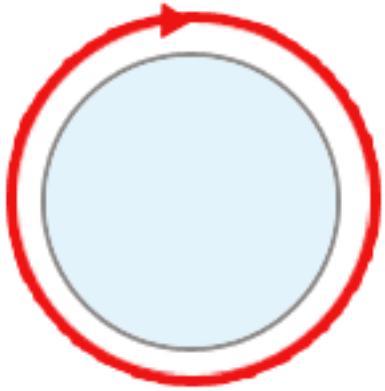

3 right angles
3 quarter turns
270°

4 right angles
4 quarter turns or full turn
360°

Which tree has turned 90° anticlockwise?

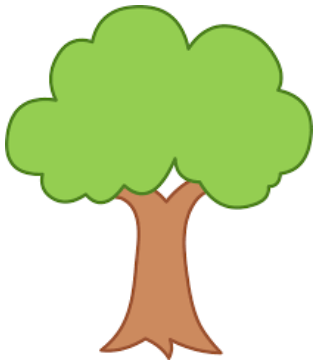

a.

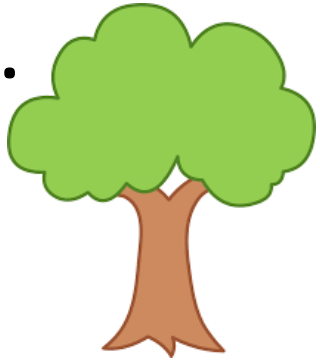

b.

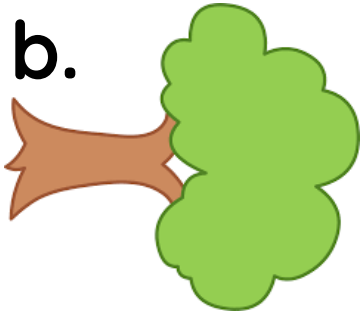

c.

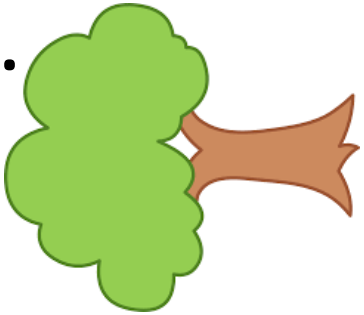

d.

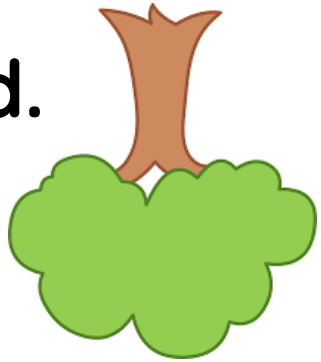

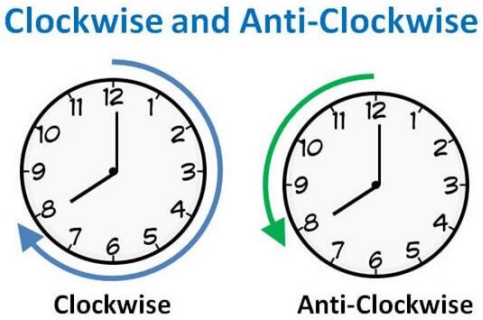

Answer

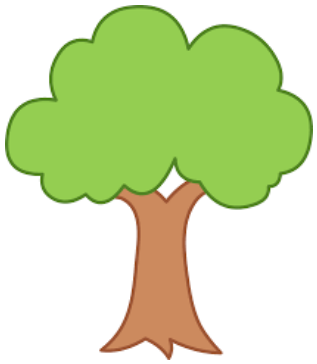

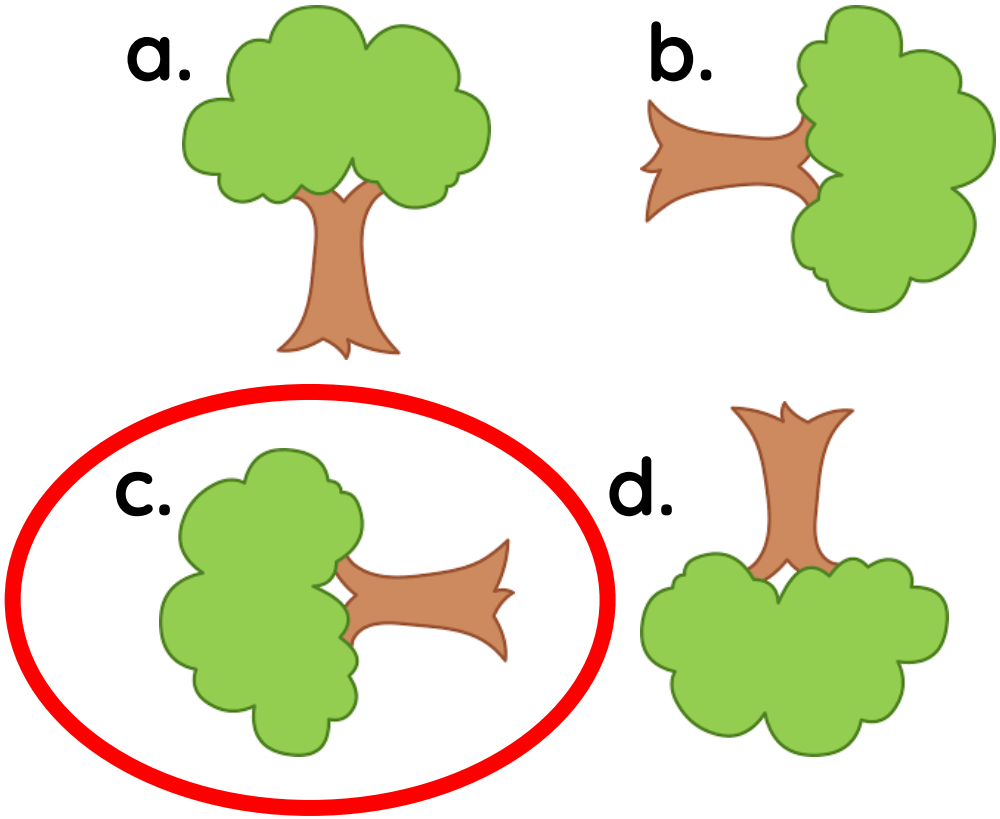
a.
b.
c.
d.

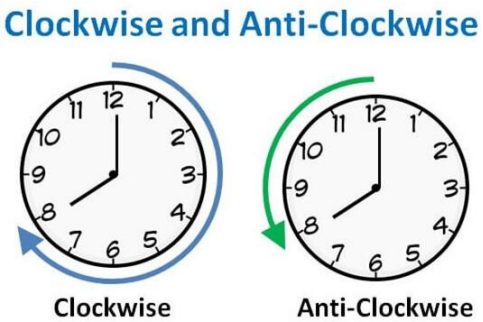
Clockwise and Anti-Clockwise
Clockwise
Anti-Clockwise

Which mouse has turned 180° clockwise?

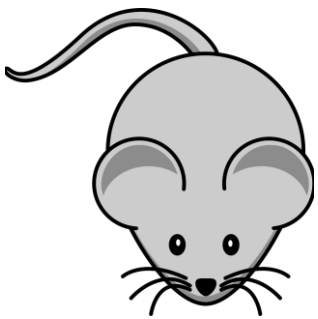

a.

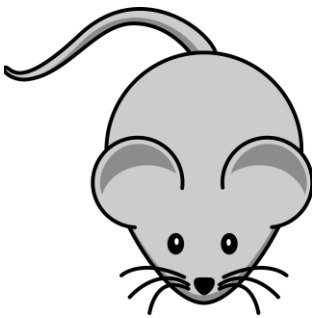

b.

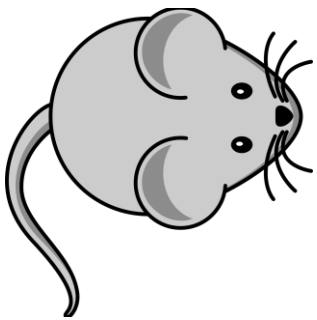

c.

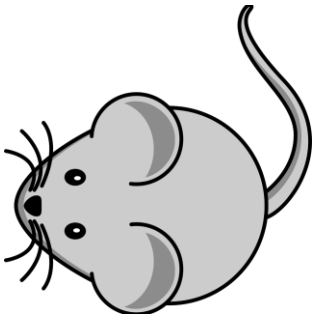

d.

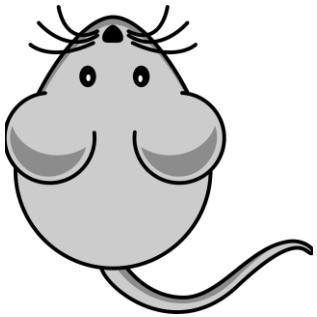

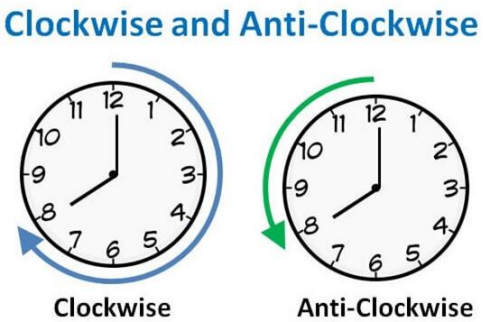

Answer

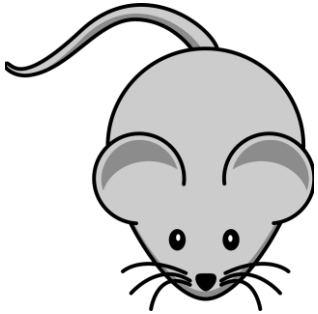

a.

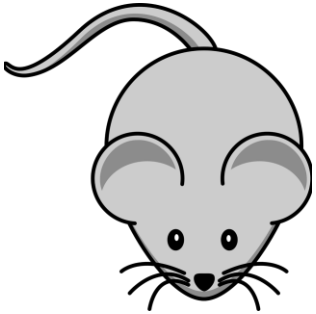

b.

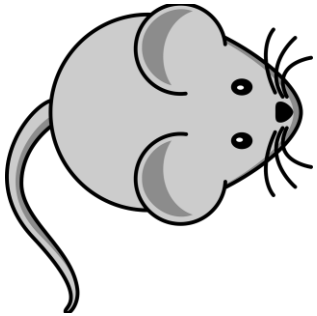

c.

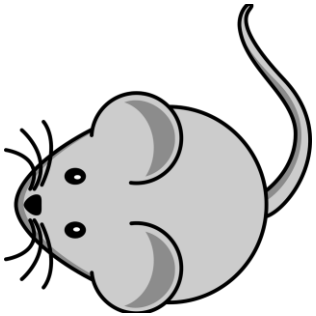

d.

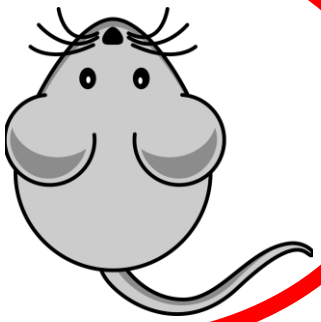

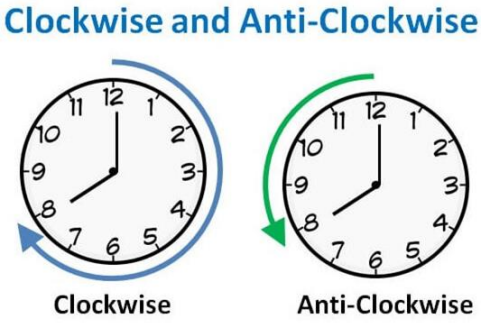

Which pineapple has turned 90° clockwise?

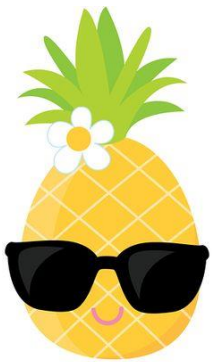

a.

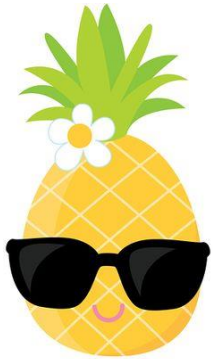

b.

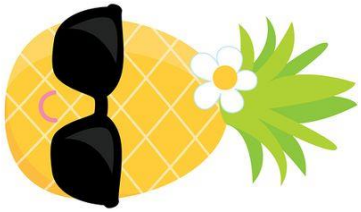

c.

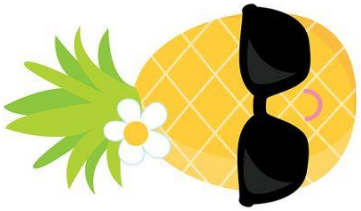

d.

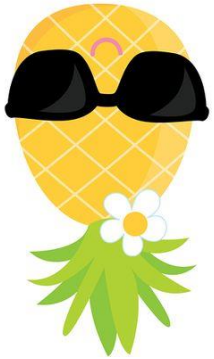

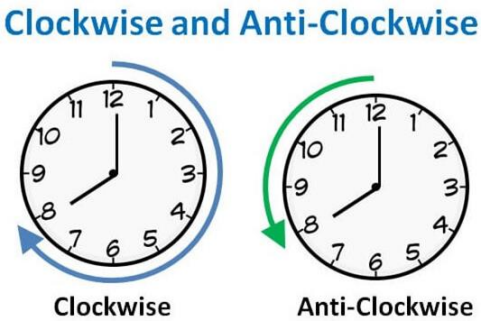

Answer

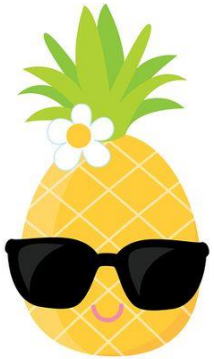

a.

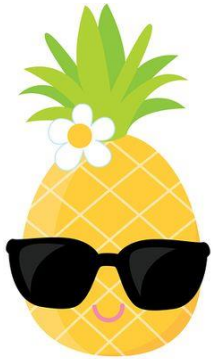

b.

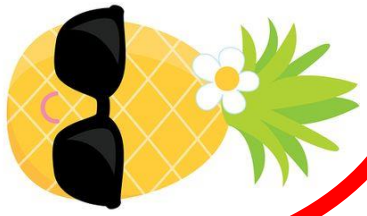

c.

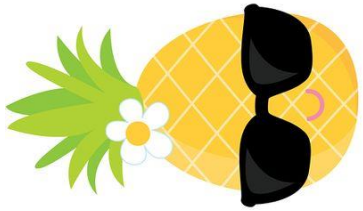

d.

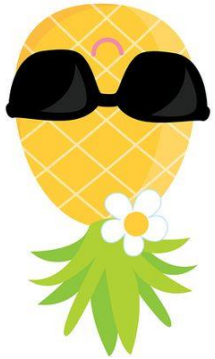

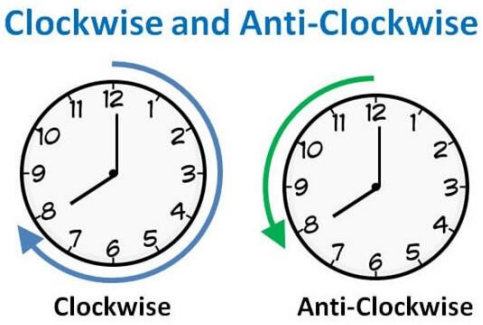

Which unicorn has turned 360° clockwise?

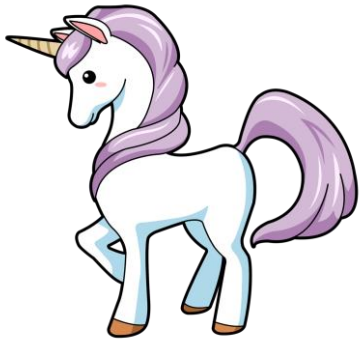

a.

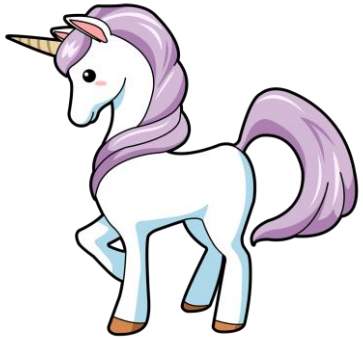

b.

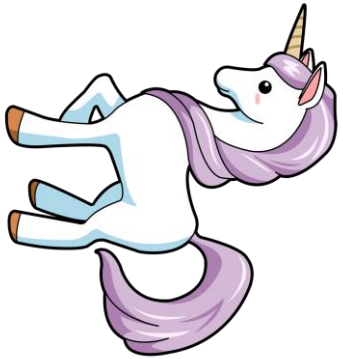

c.

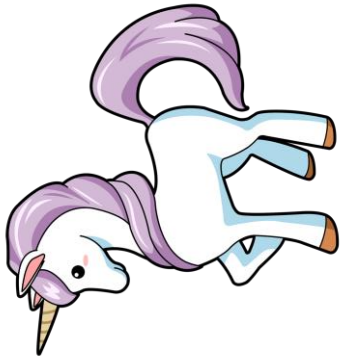

d.

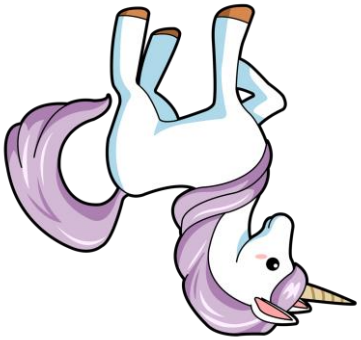

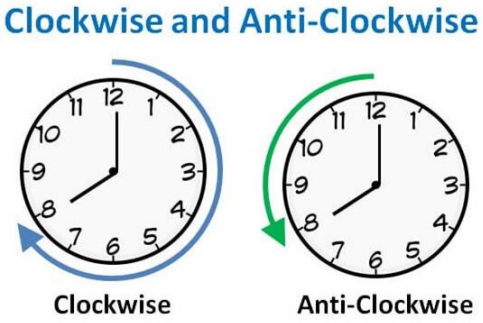

Answer

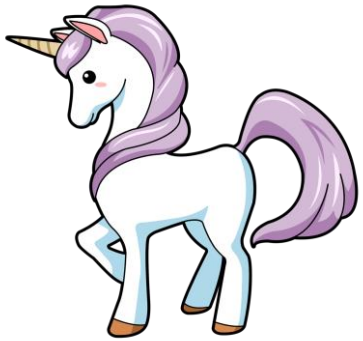

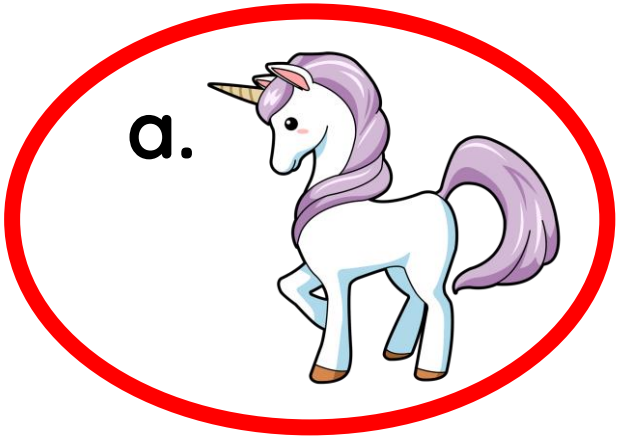
a.

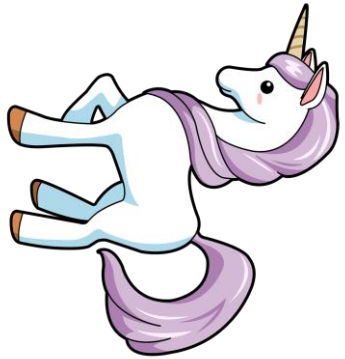
b.

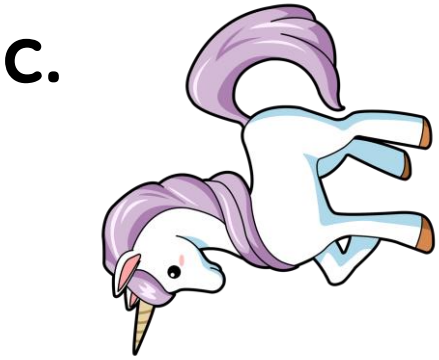
c.

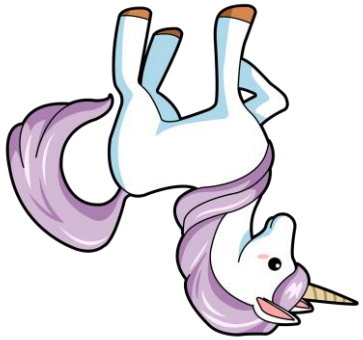
d.

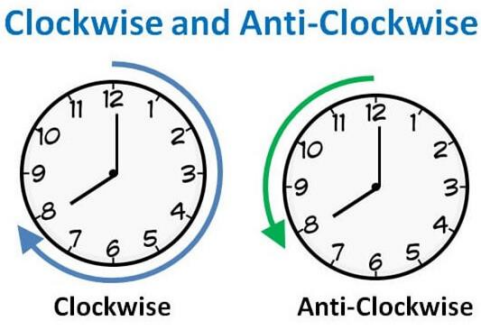
Clockwise and Anti-Clockwise
Clockwise
Anti-Clockwise

Which Pocahontas has turned 180° anticlockwise?

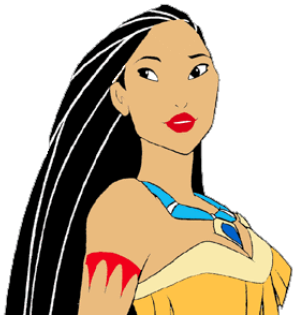

a.

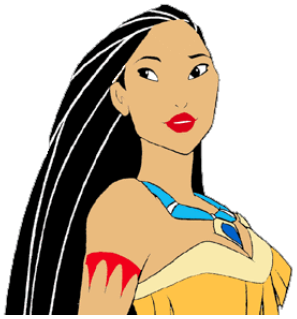

b.

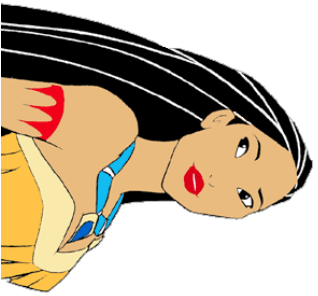

c.

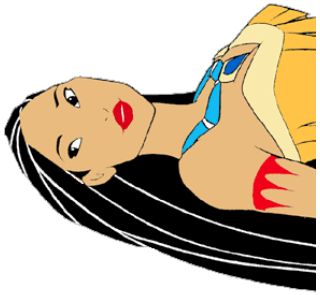

d.

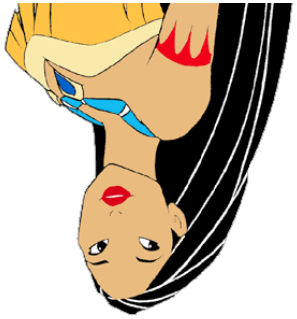

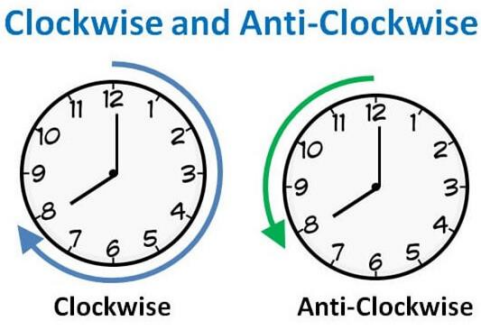

Answer

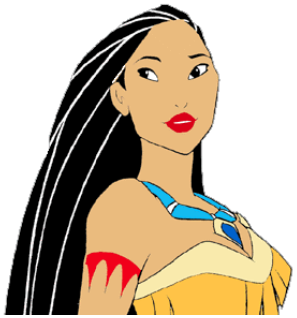

a.

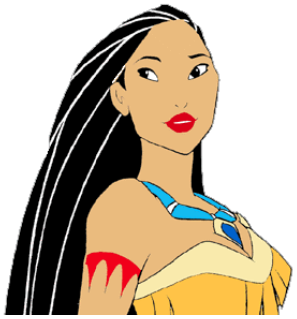

b.

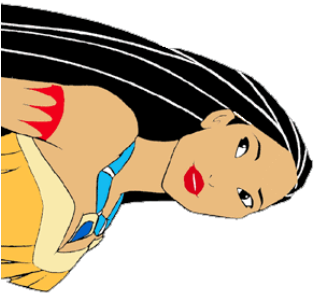

c.

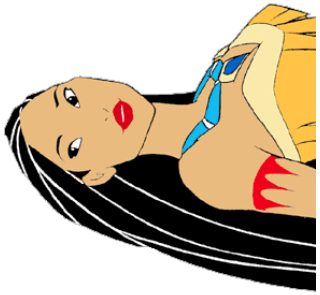

d.

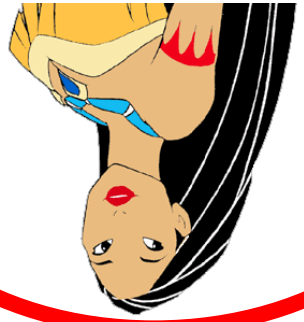

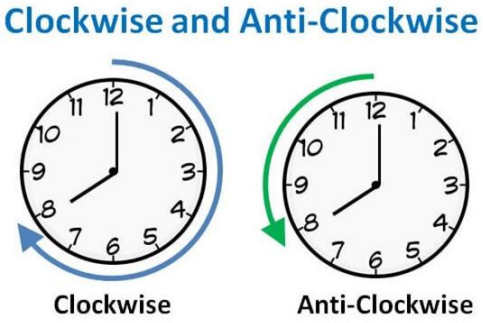

Which Pikachu has turned 270° clockwise?

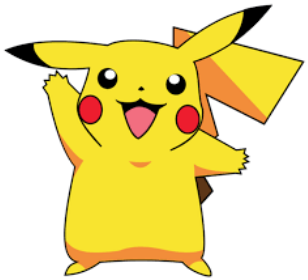

a.

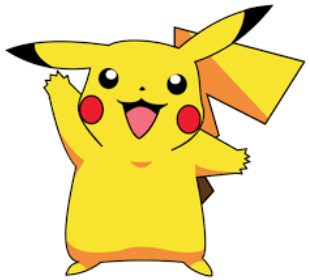

b.

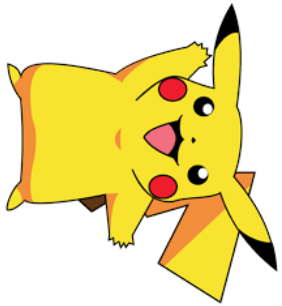

c.

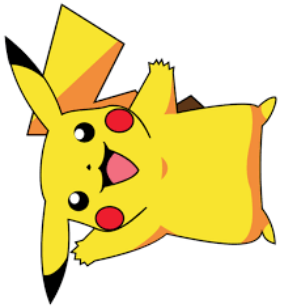

d.

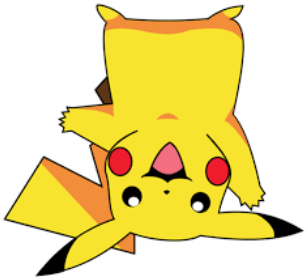

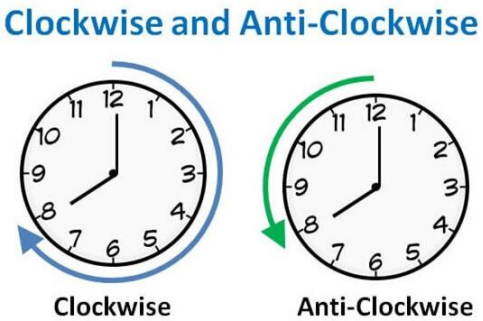

Answer

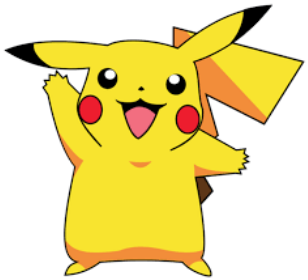

a.

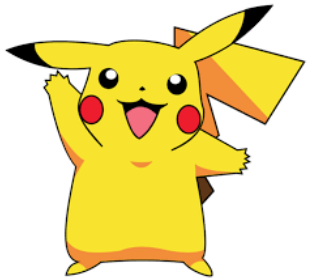

b.

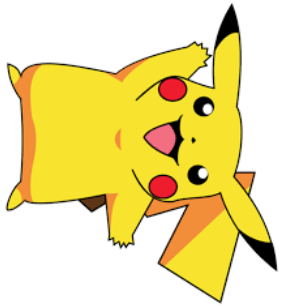

c.

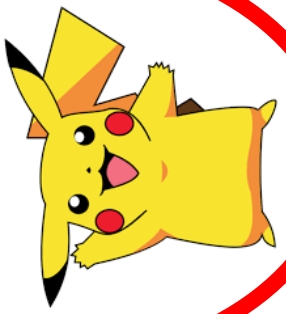

d.

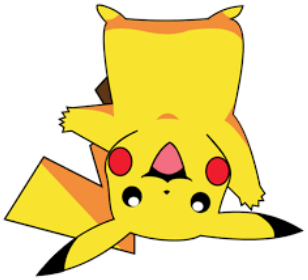

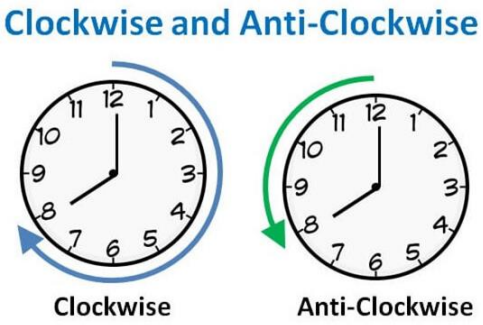

How many did you answer correctly?

/6