# 2D Shape Quiz

# What properties does a 2D SHAPE have ?

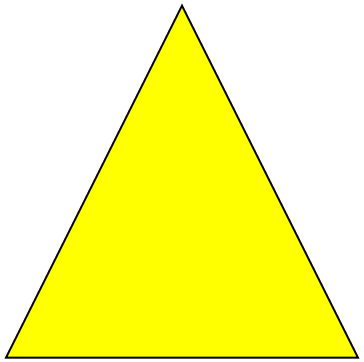

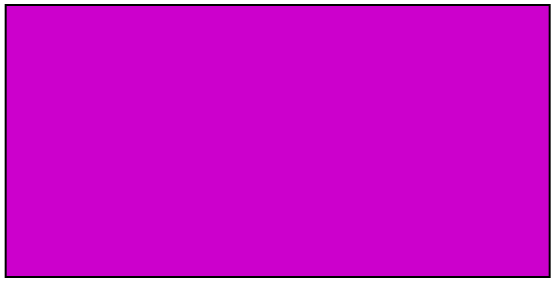

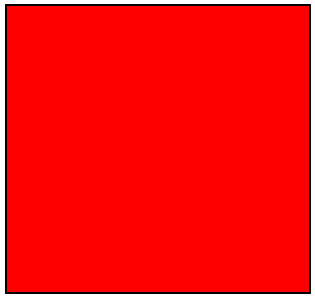

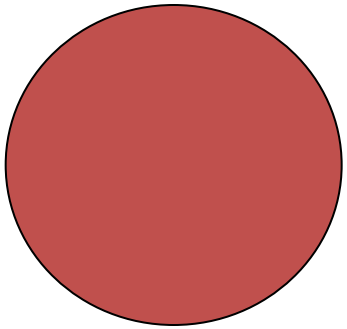

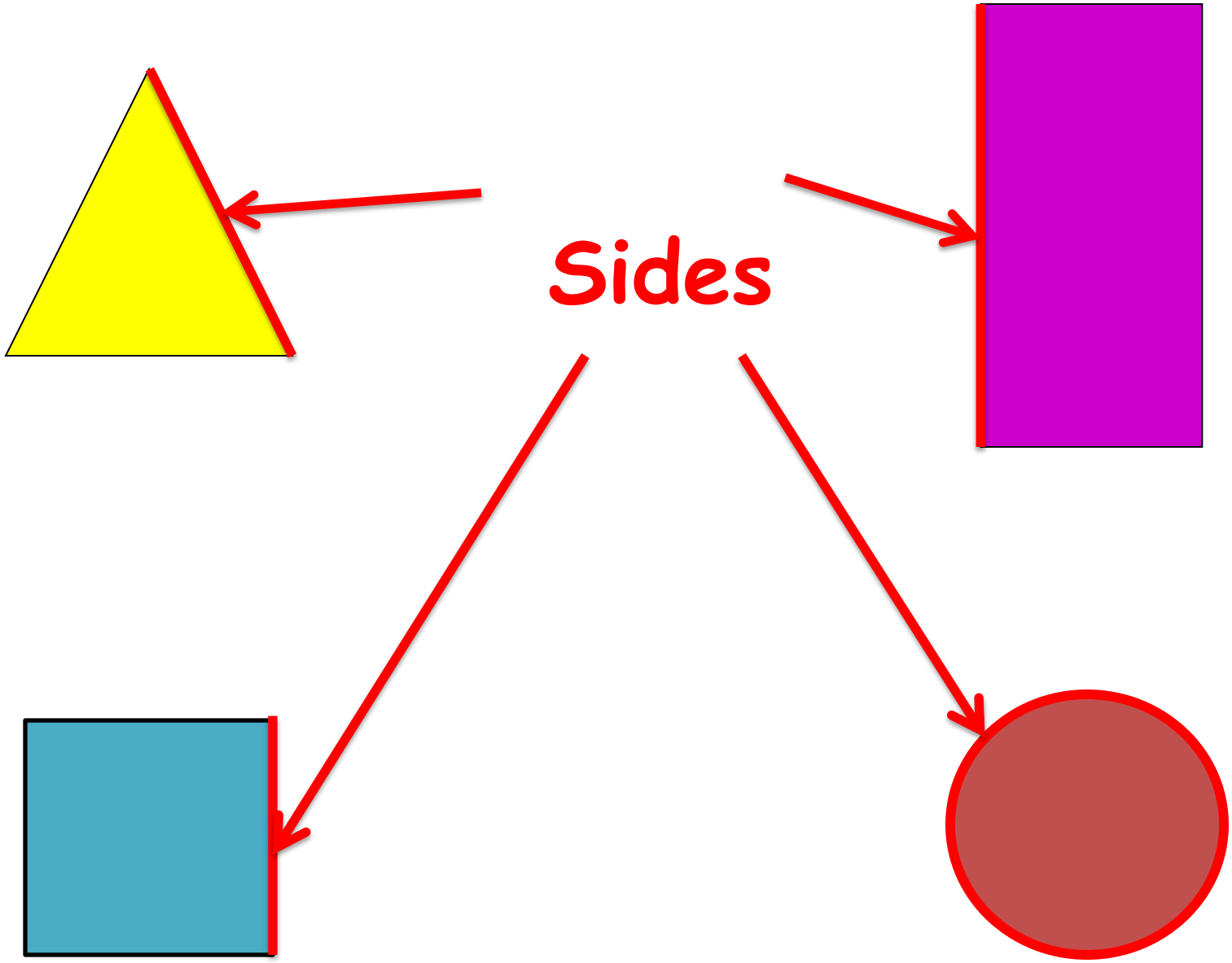
Sides

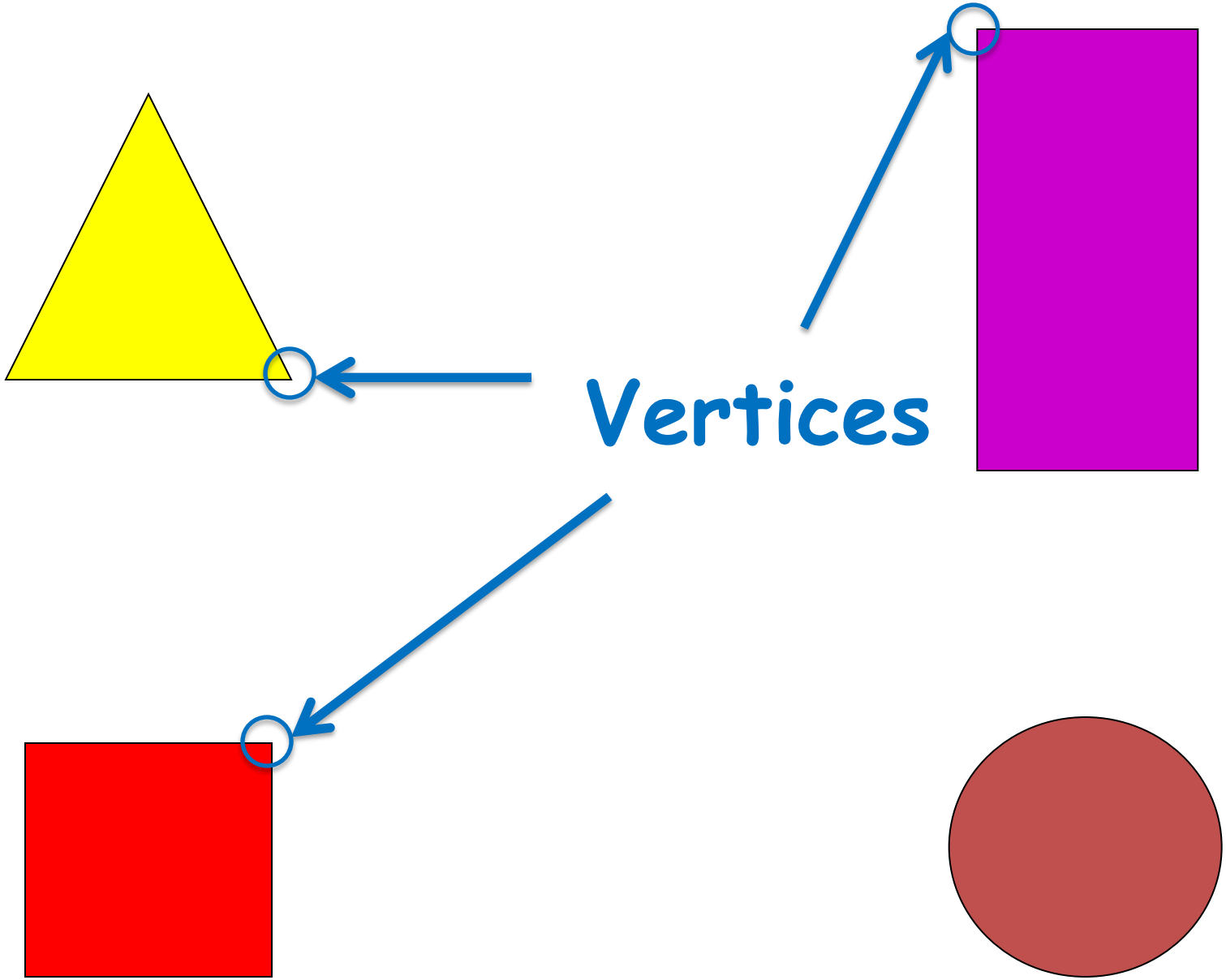
Vertices

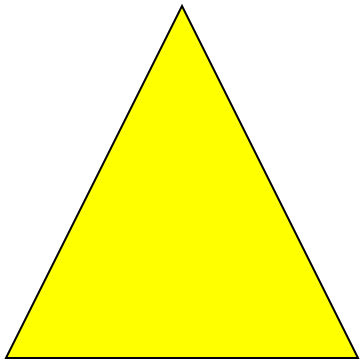

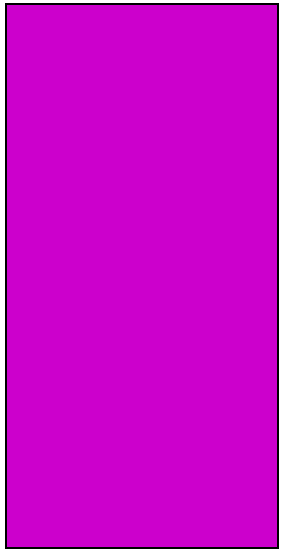

# Can you guess the shape?

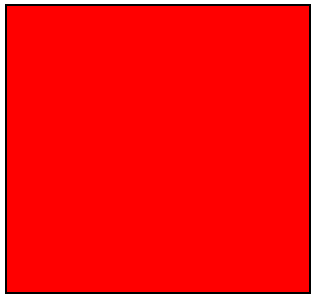

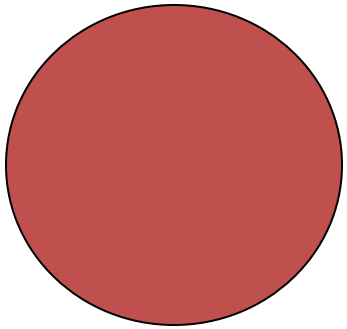

I am a flat shape.

I have 1 curved side.

I have no vertices.

What shape am I?

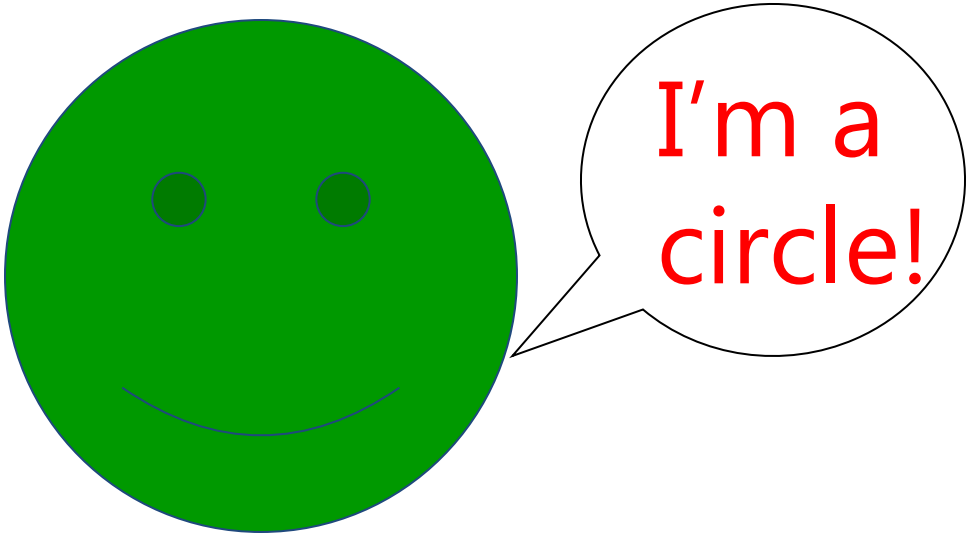
I'm a circle!

I am a flat shape.

I have 1 straight sides.

I have 1 curved side.

I have 0 vertices.

What shape am I?

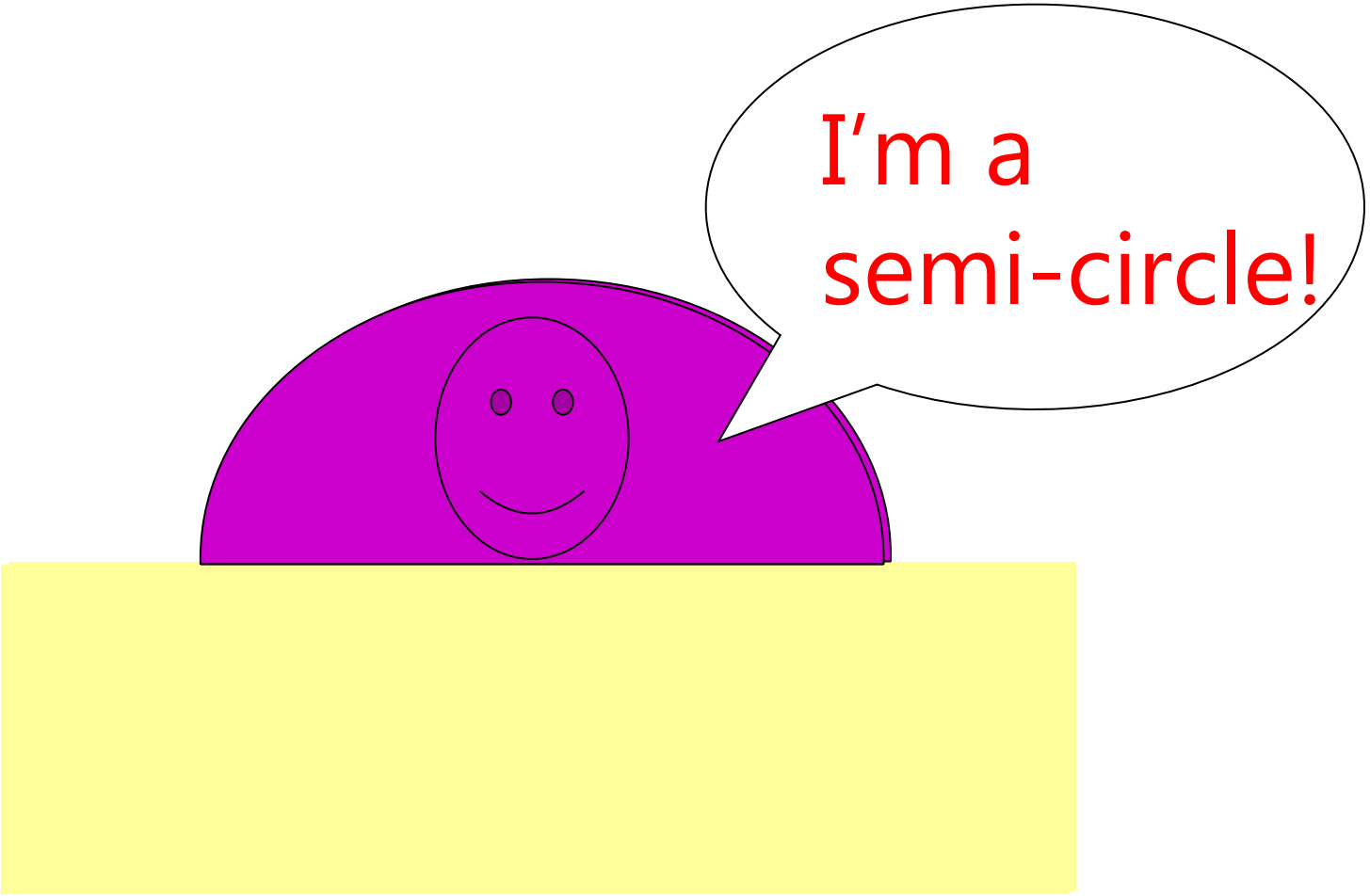
I’m a
semi-circle!

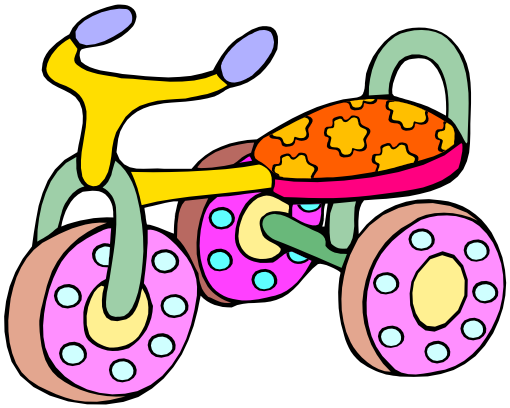

I am a flat shape.

I have 3 straight sides.

I have 3 vertices.

What shape am I?

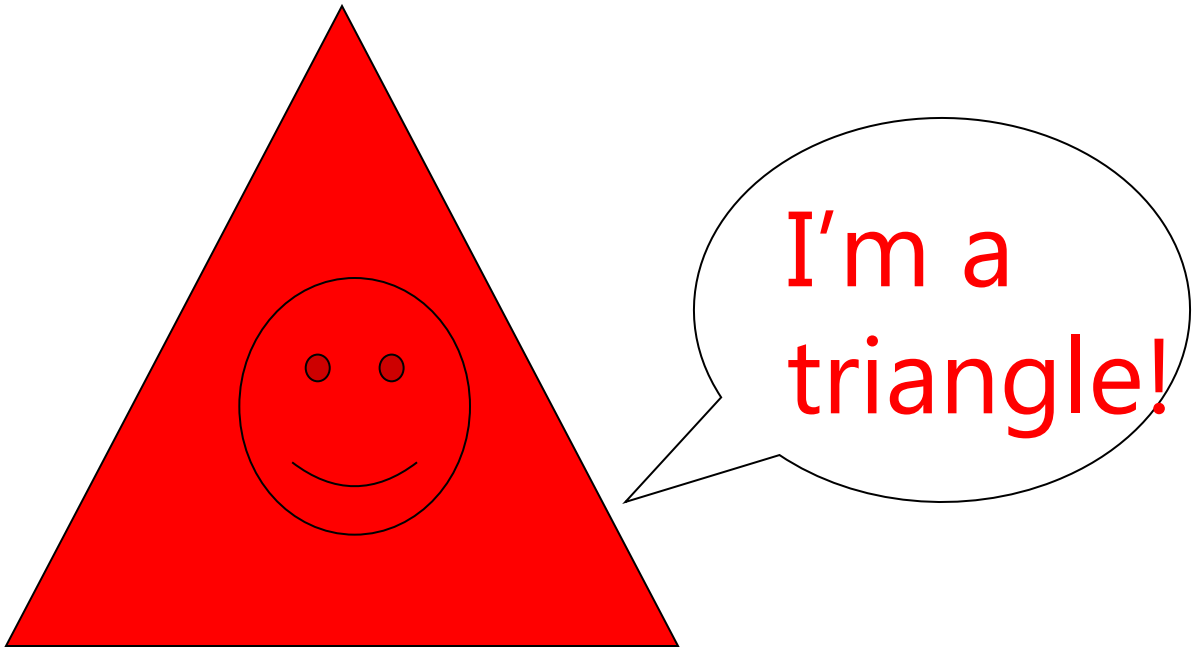
I'm a triangle!

I am a flat shape.

I have 4 straight sides.

I have 4 vertices.

All my sides are the same length.

What shape am I?

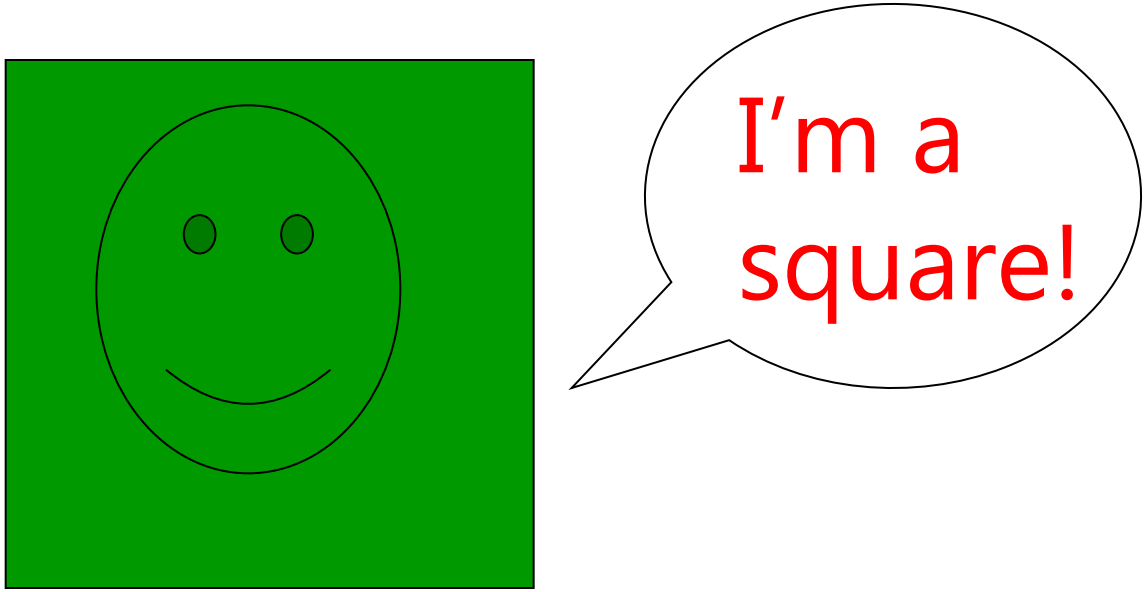
I’m a square!

I am a flat shape.

I have 4 straight sides.

I have 4 vertices.

I have two short sides and two long sides.

What shape am I?

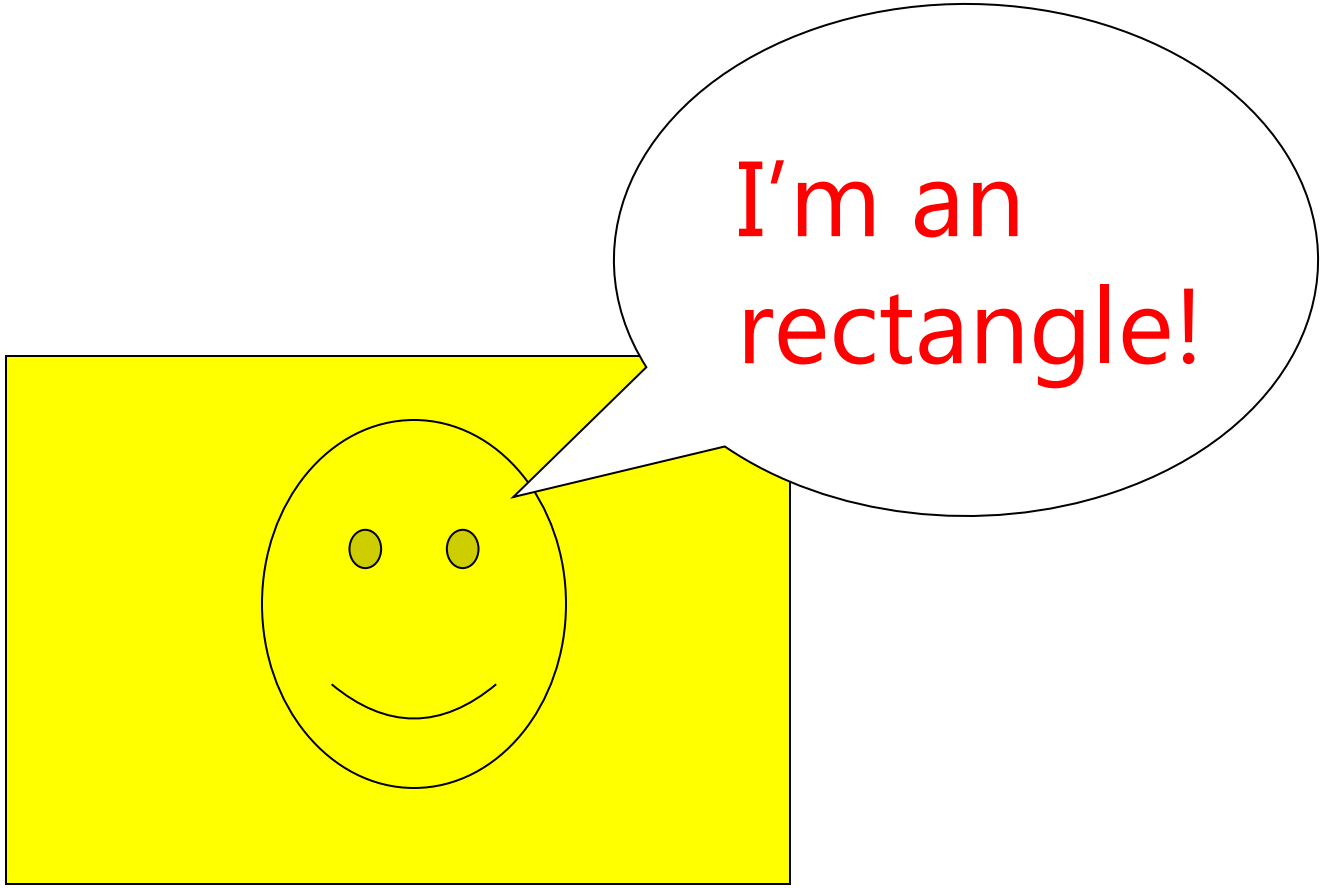
I’m an rectangle!

We are all quadrilaterals.

We all have 4 sides.

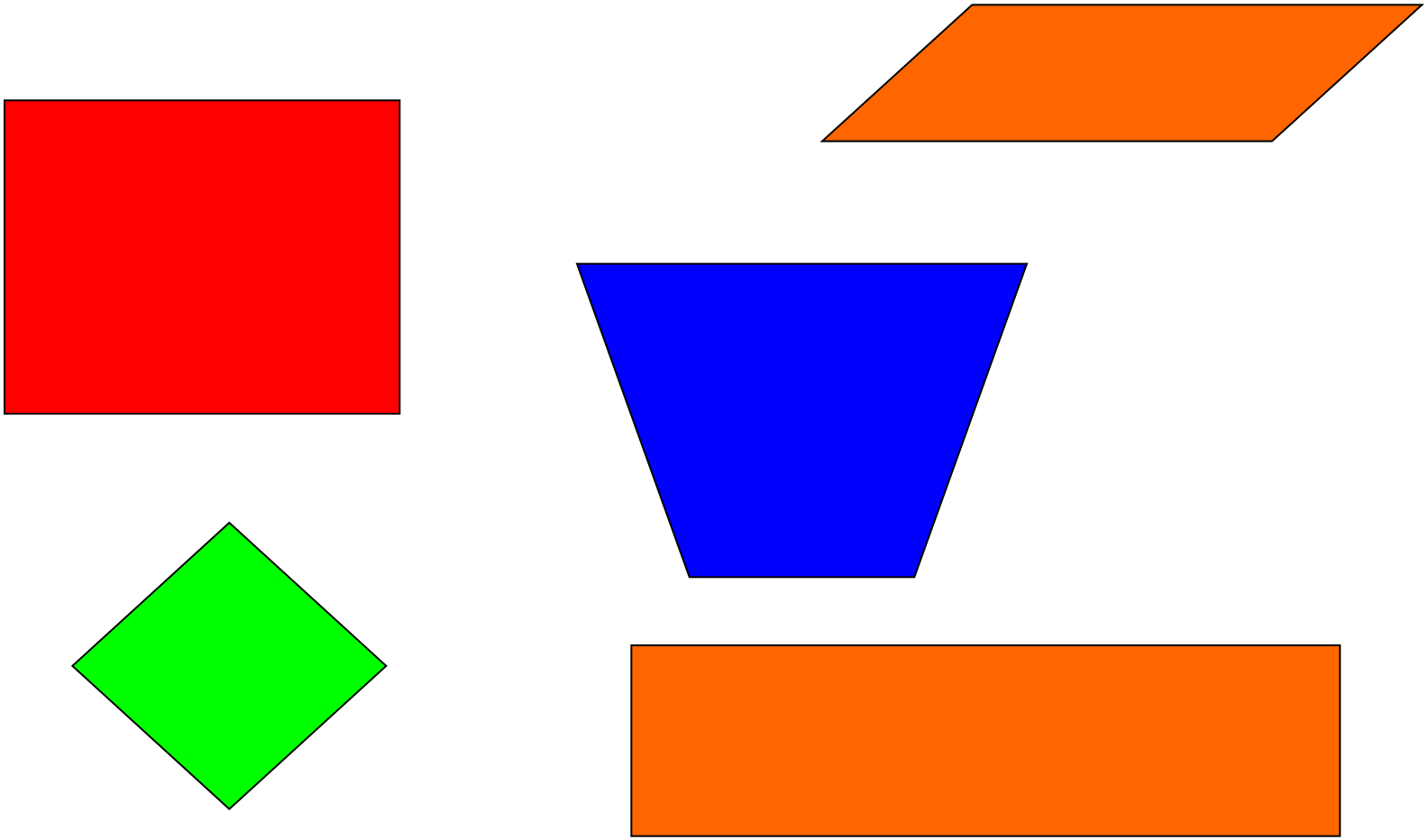

I am a flat shape.

I have 5 straight sides.

I have 5 vertices.

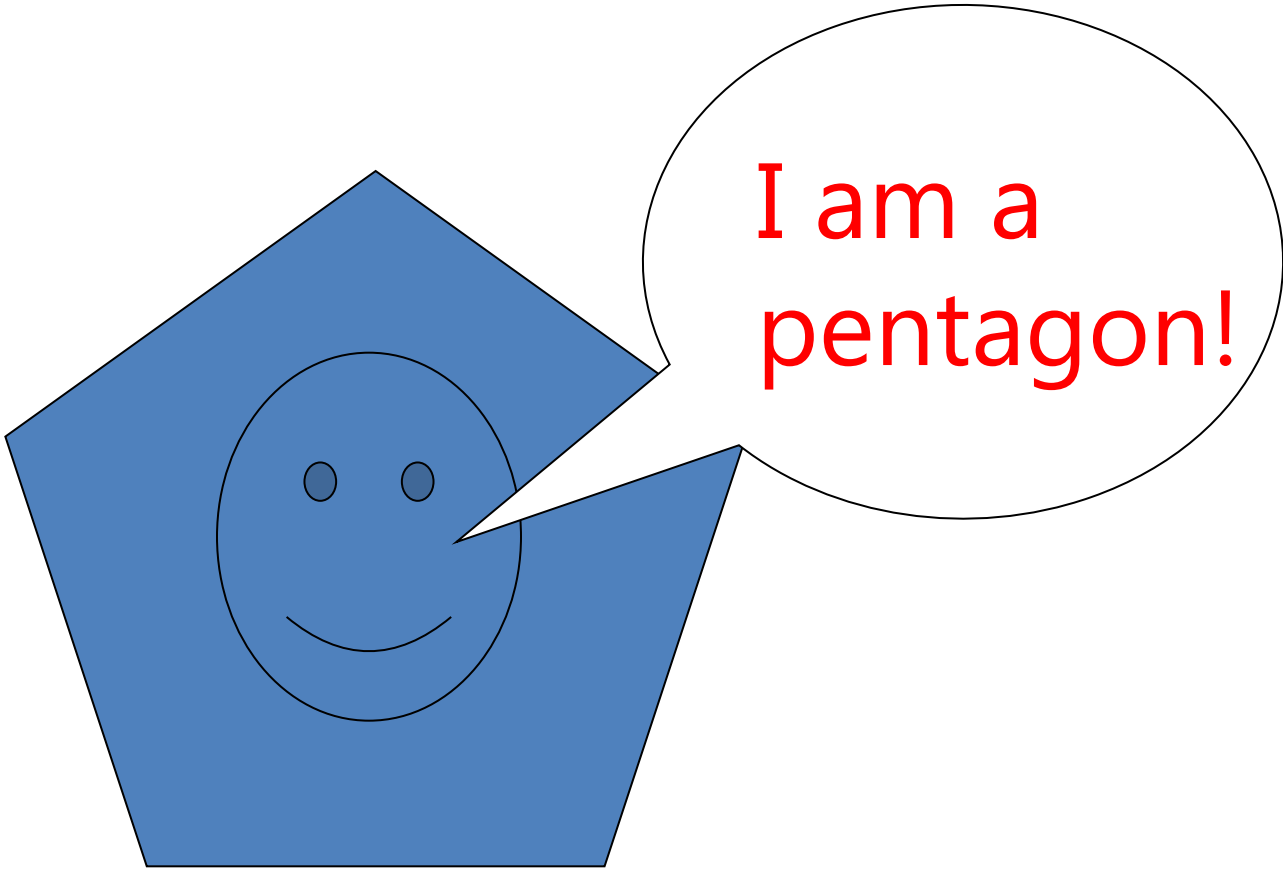

What shape am I?

I am a pentagon!

I am a flat shape.

I have 6 straight sides.

I have 6 vertices.

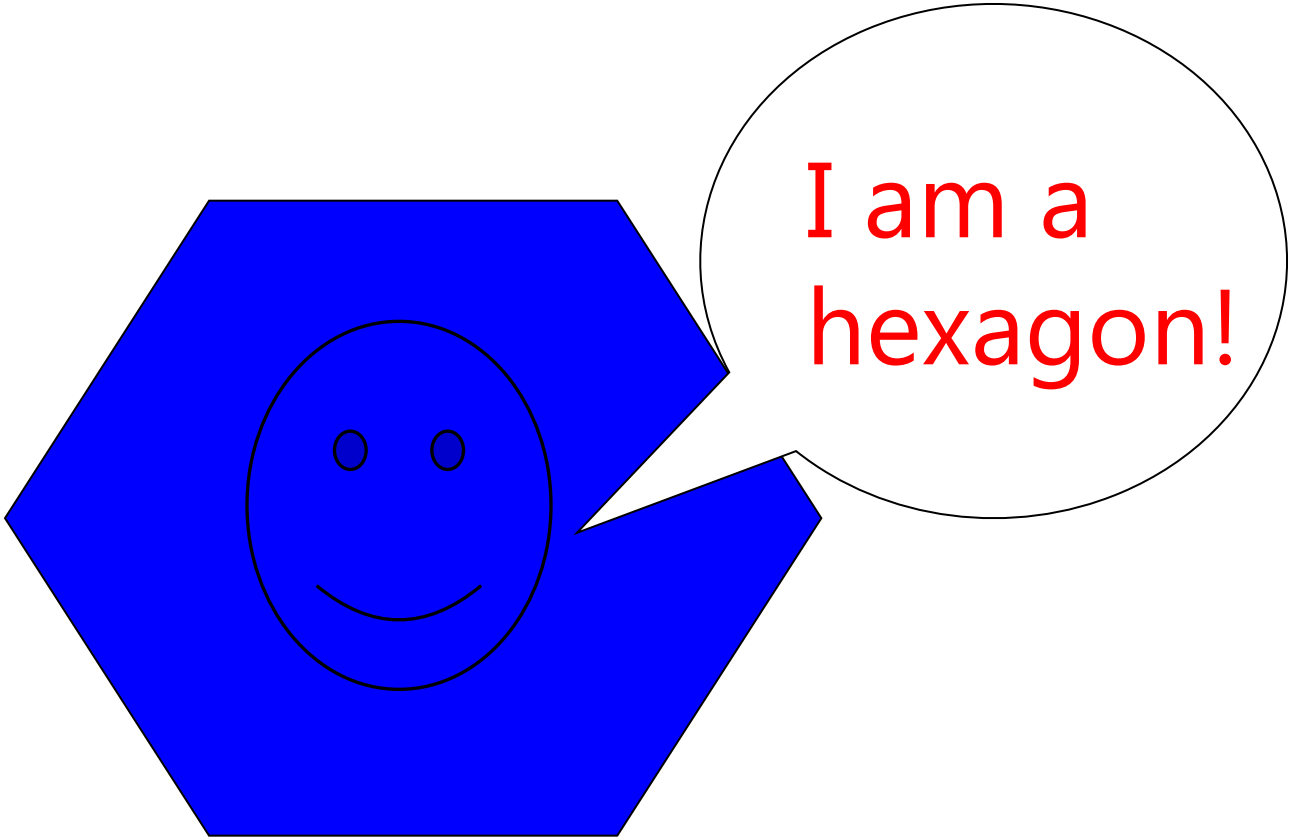

What shape am I?

I am a hexagon!

I am a flat shape.

I have 7 straight sides.

I have 7 vertices.

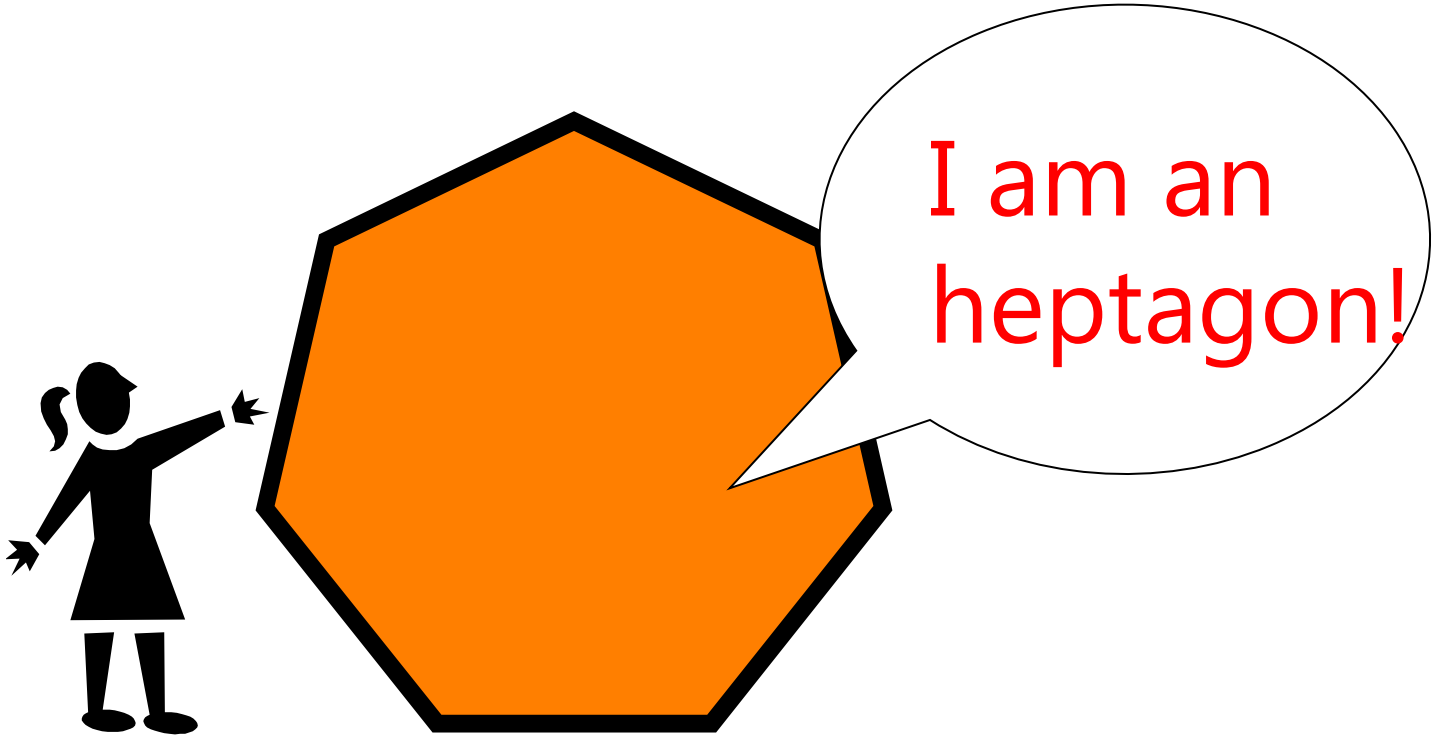

What shape am I?

I am an heptagon!

I am a flat shape.

I have 8 straight sides.

I have 8 vertices.

What shape am I?

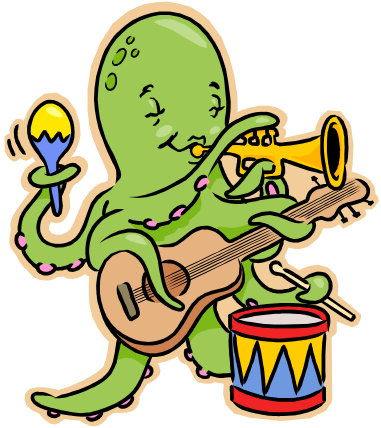

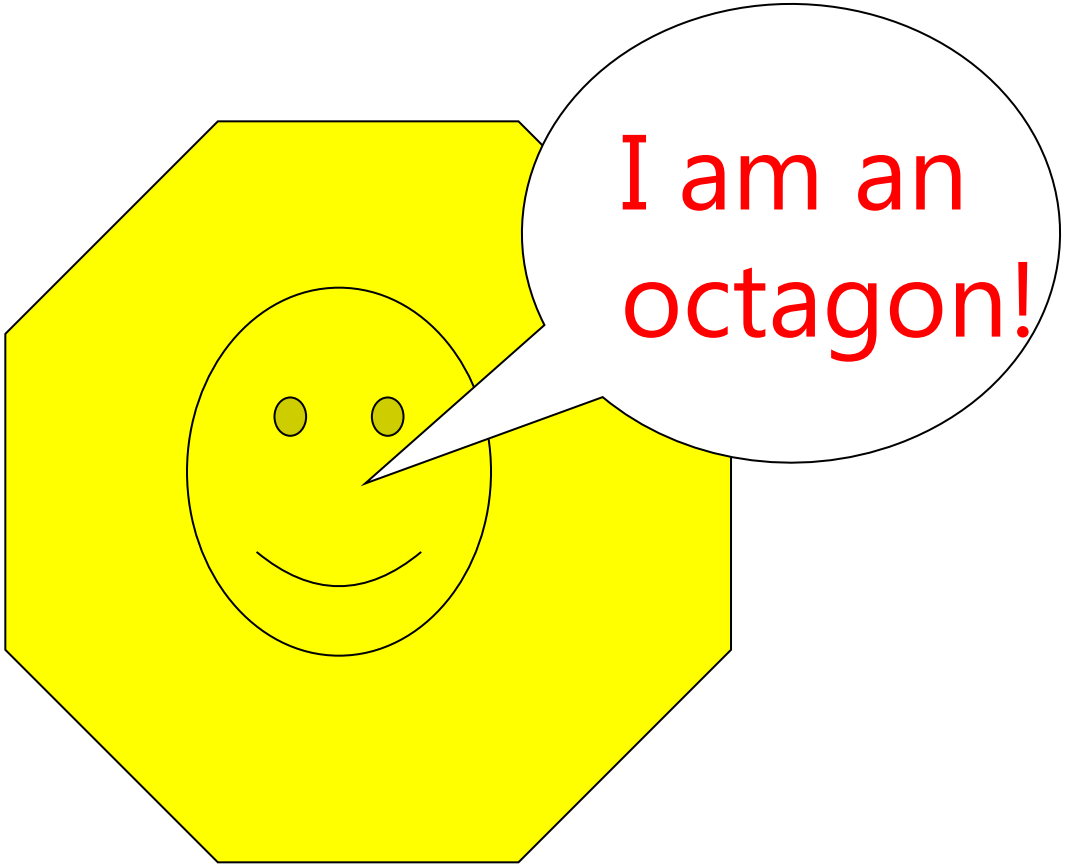
I am an octagon!

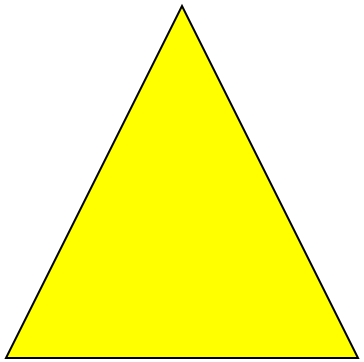

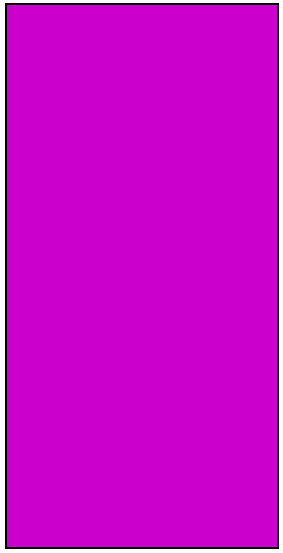

# WELL DONE!

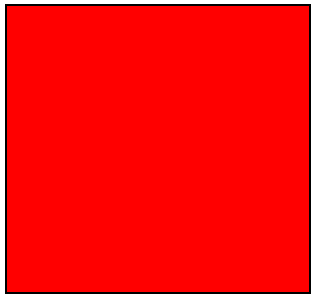

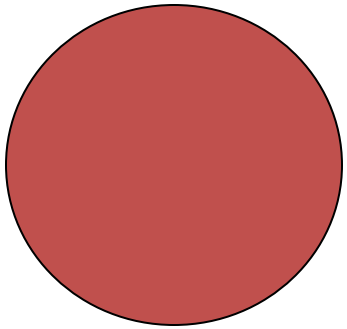